Group _____ Name _____ Number _____ Core 1 or 2

Topic 5: Adding & Subtracting Integers - Block 2 Homework

1. The opposite of 3 is _____.

   The opposite of a number is also known as its _____ _____.

2.

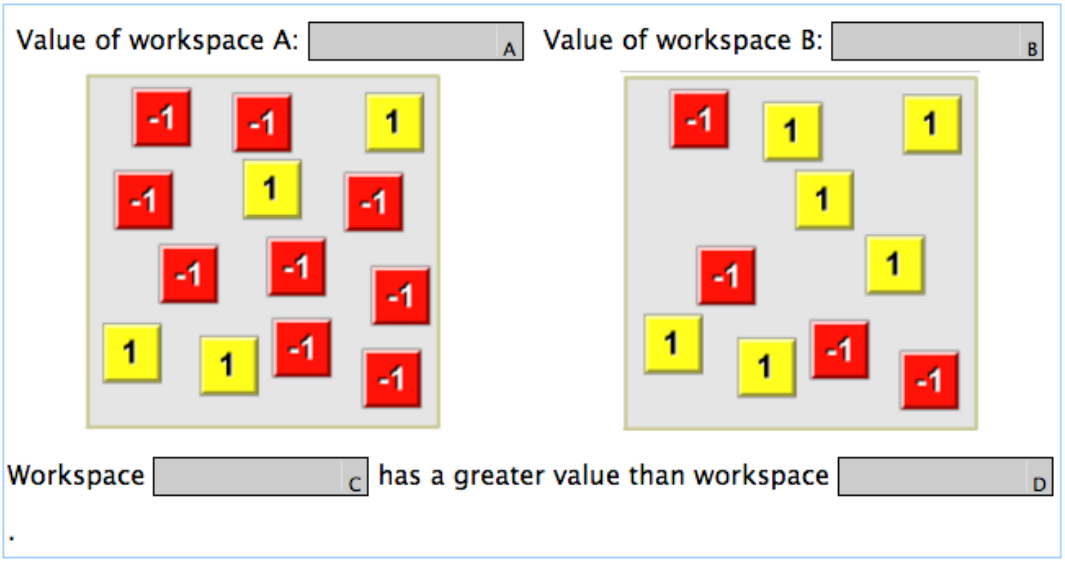

Identify the value of each workspace. Then tell which workspace has the greater value.

3.

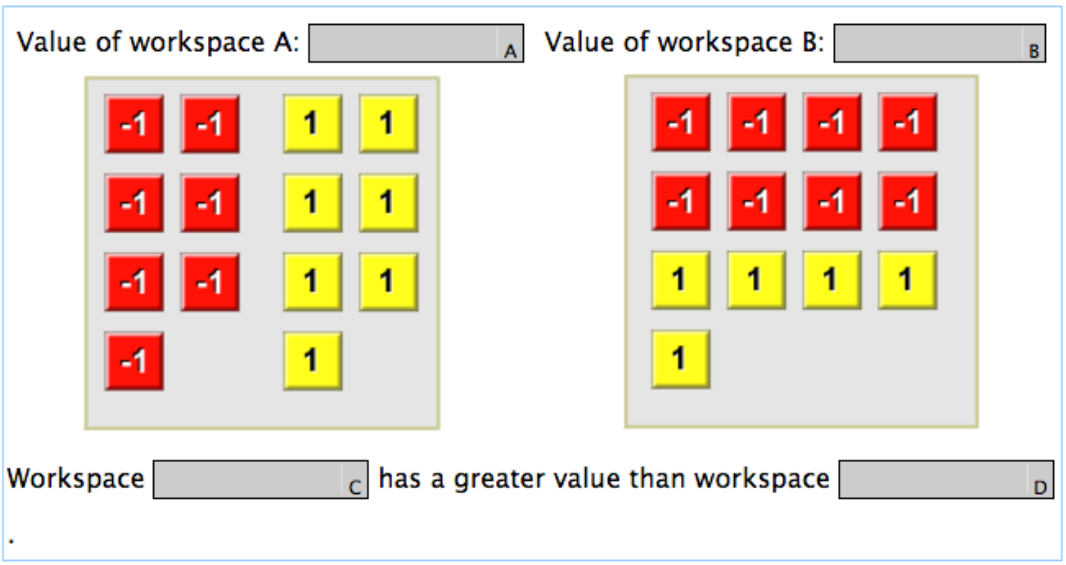

Identify the value of each workspace. Then tell which workspace has the greater value.

4.

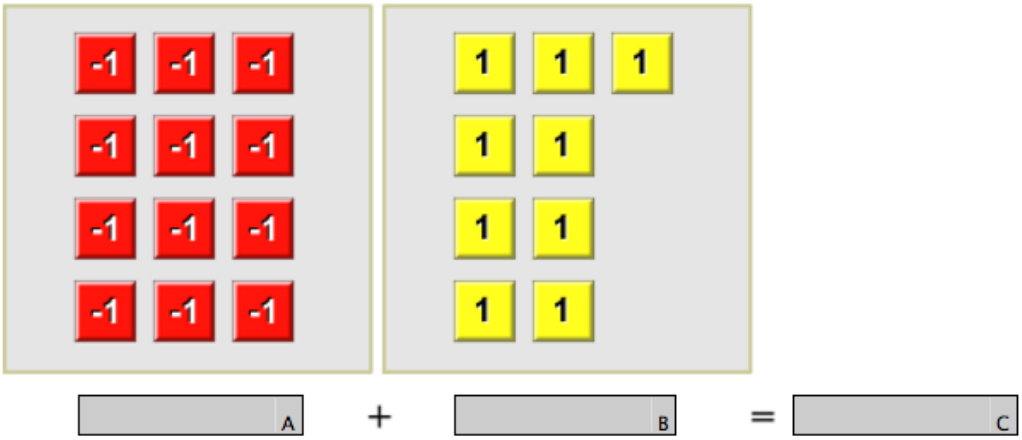

Create a number sentence that represents the workspace. Fill in the blanks.

5.

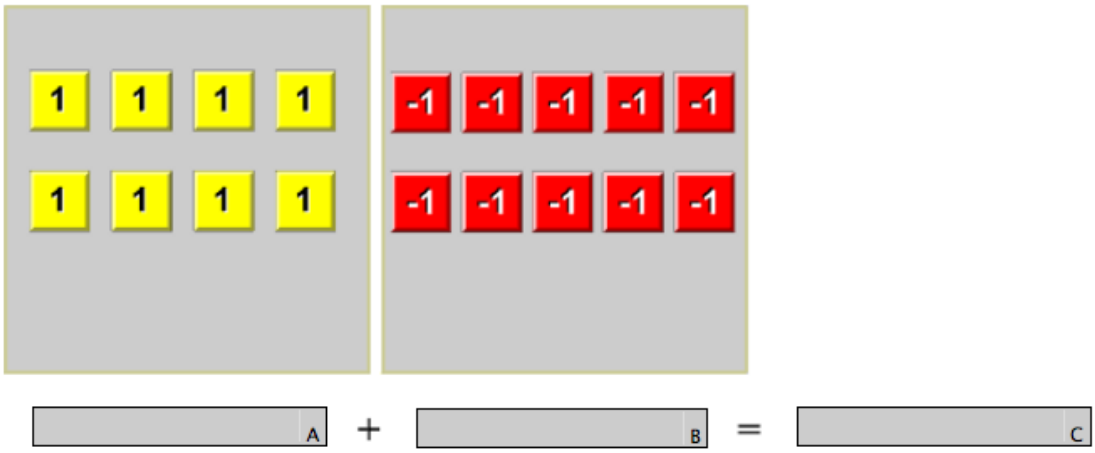

The workspace models a sum. Create a number sentence that represents the sum. Fill in the blanks.